Number Shape Number Bonds to 20 Missing Numbers

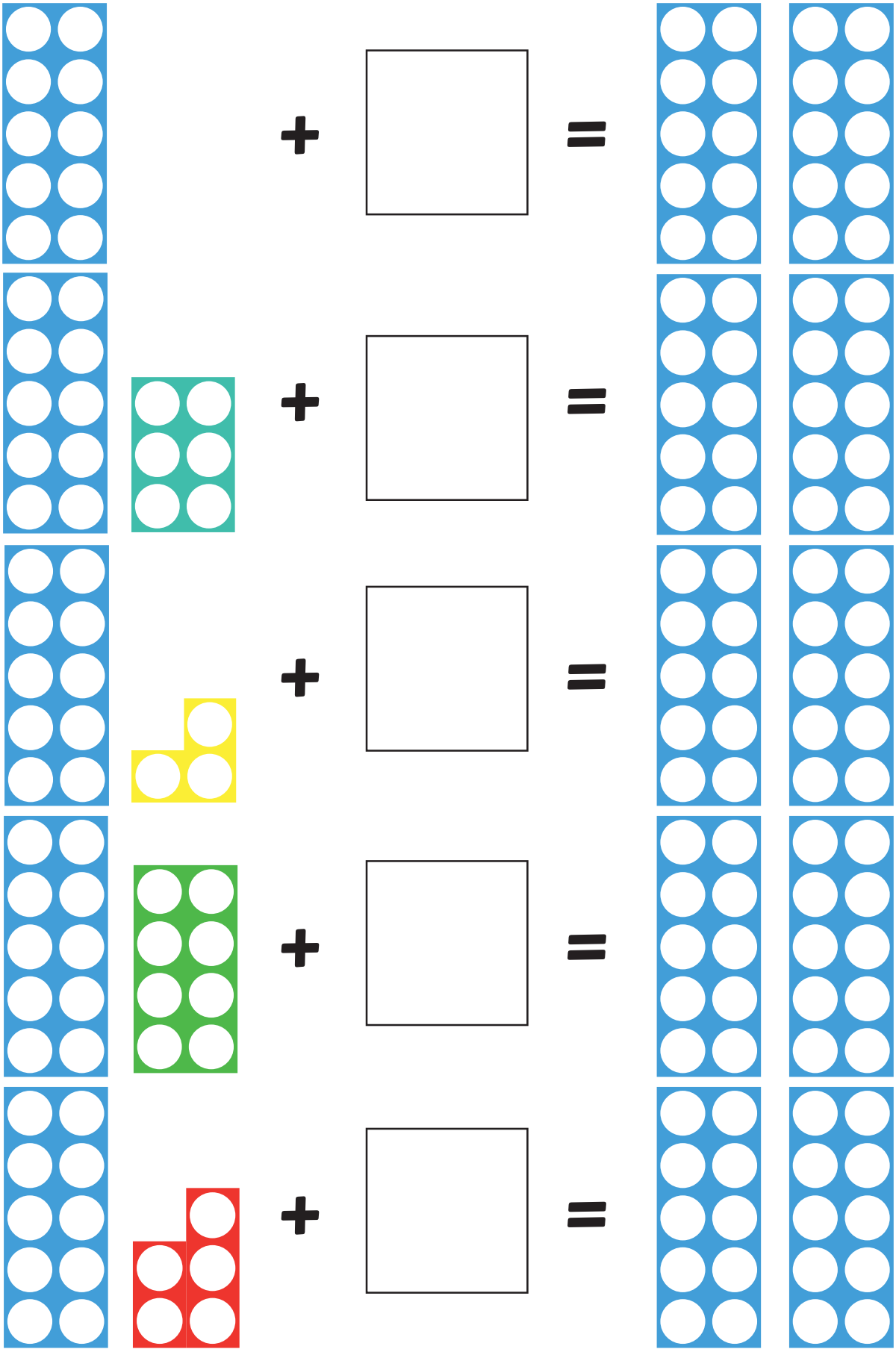

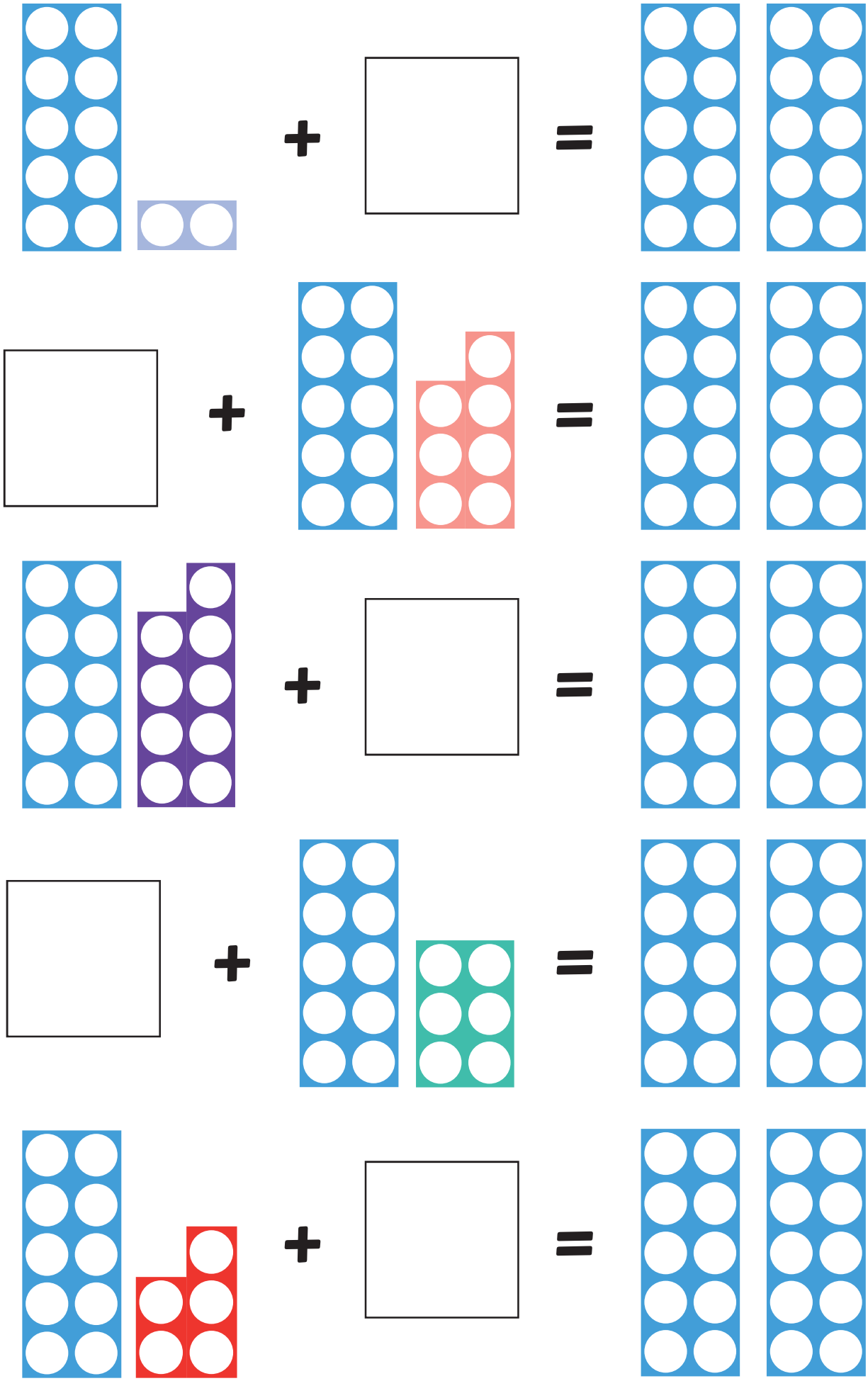

Use the number shapes to work out the missing number in each question.